L.I : To count in 10s.

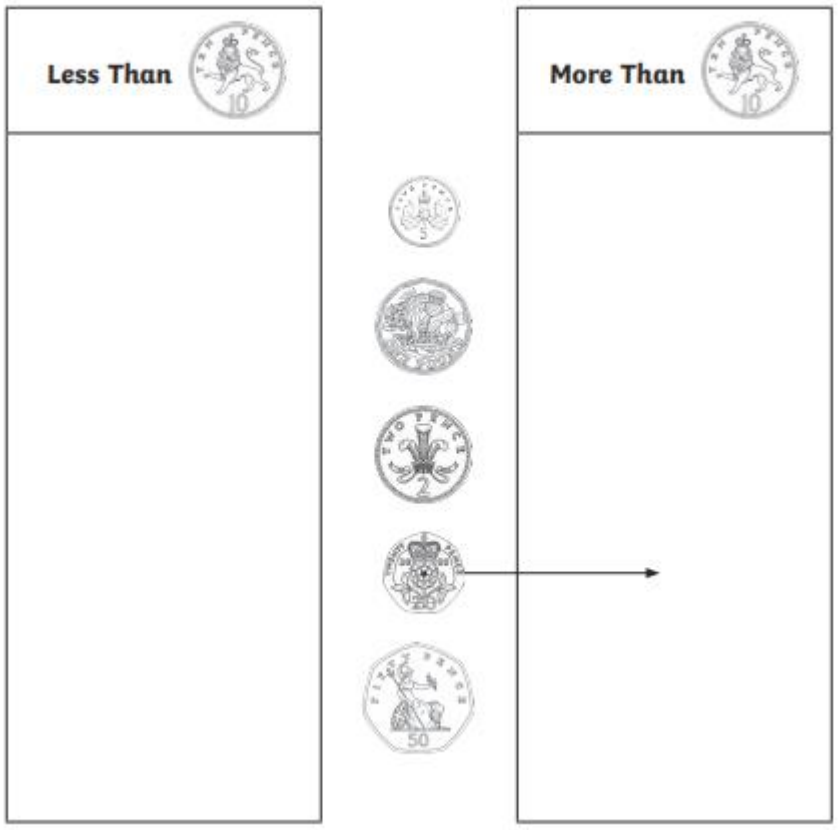

Match each coin to the correct box. One has been done for you.

L.I : To count in 10s.

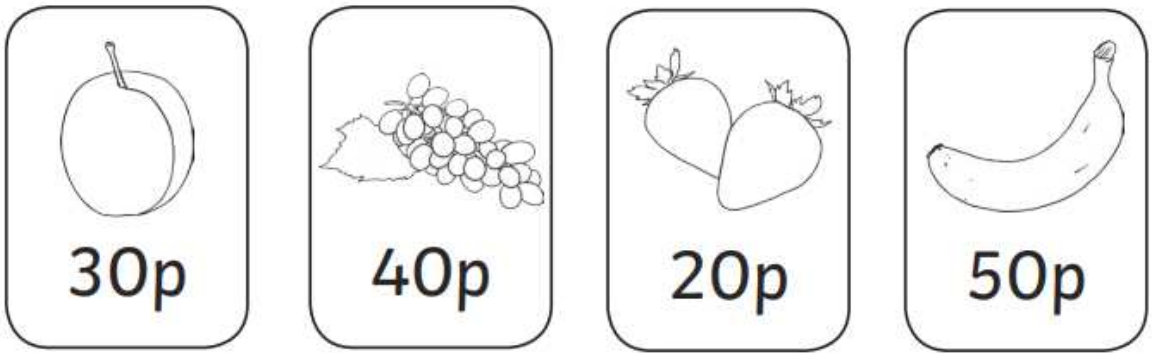

Look at these four fruits:

Anisha buys **three different fruits**.

She spends exactly **£1**.

Tick the **three** fruits that she buys.

Use jottings to prove your answer.